Name:_____

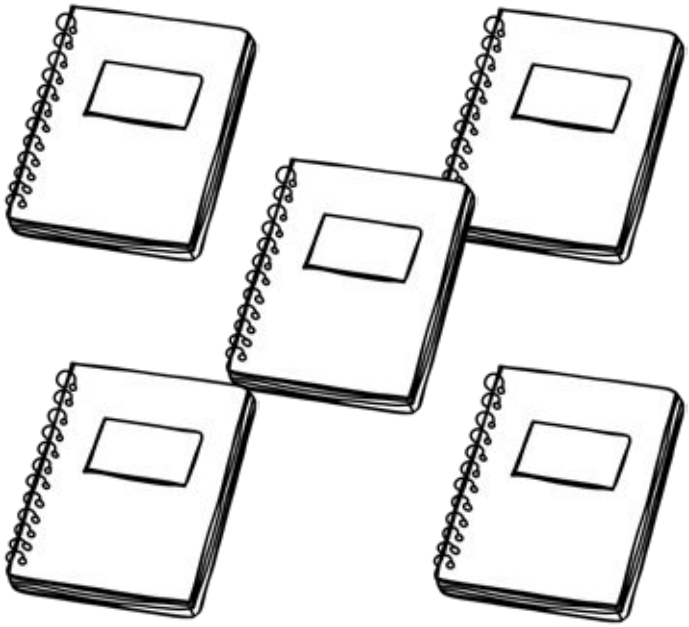

How many objects? Circle the correct number.

Counting to 10

6

5

4

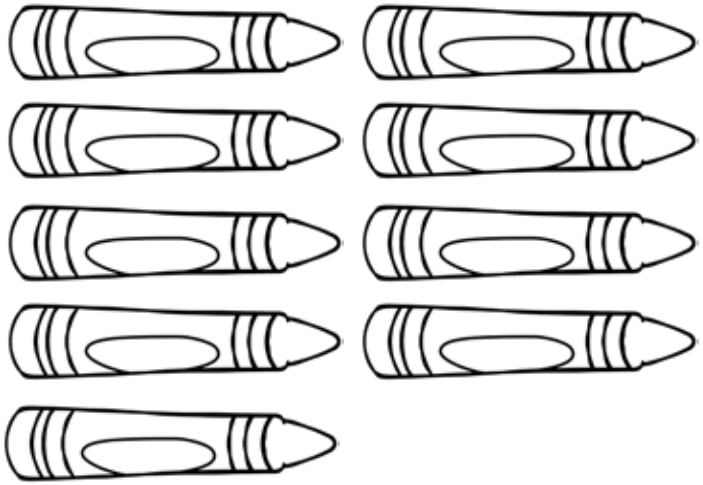

9

8

7

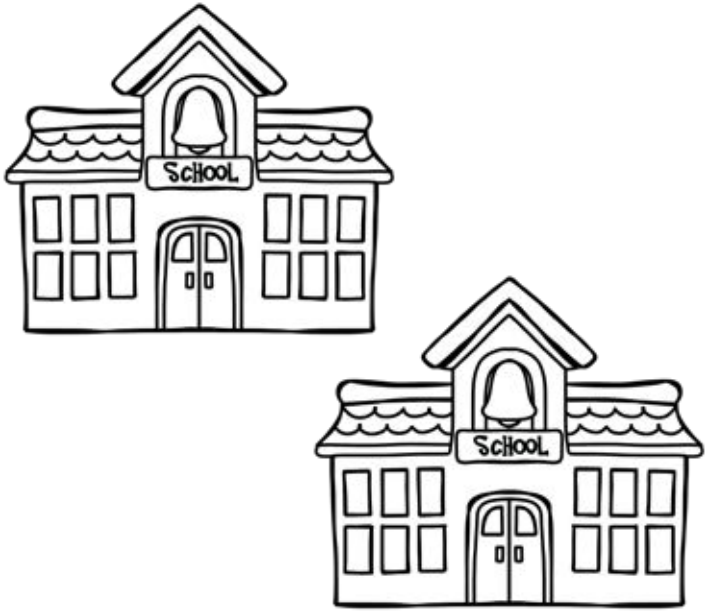

1

3

2

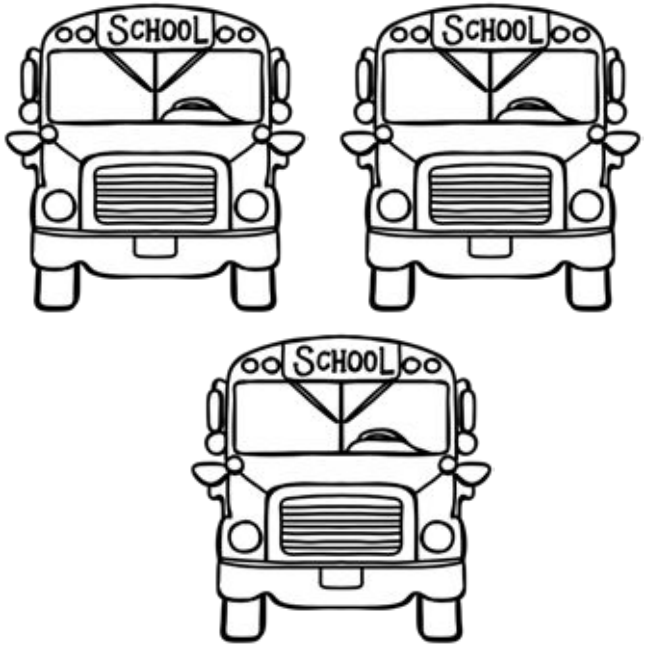

4

2

3

© Rhoda Design Studio 2020