NAME:

GRAPHING BUGS

DIRECTIONS: Look at the picture. Say the word. Color the beginning sound. Write the blend on the line to finish the word.

Color how many on the graph.

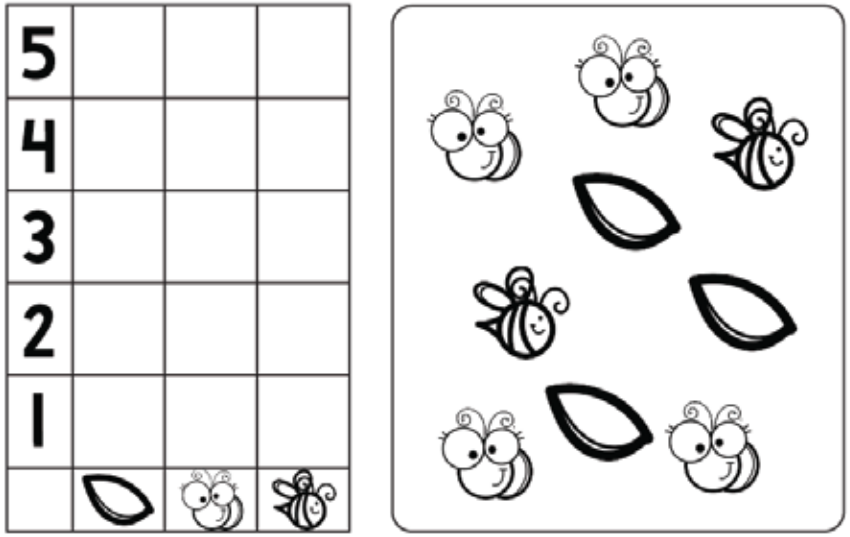

Which has less?

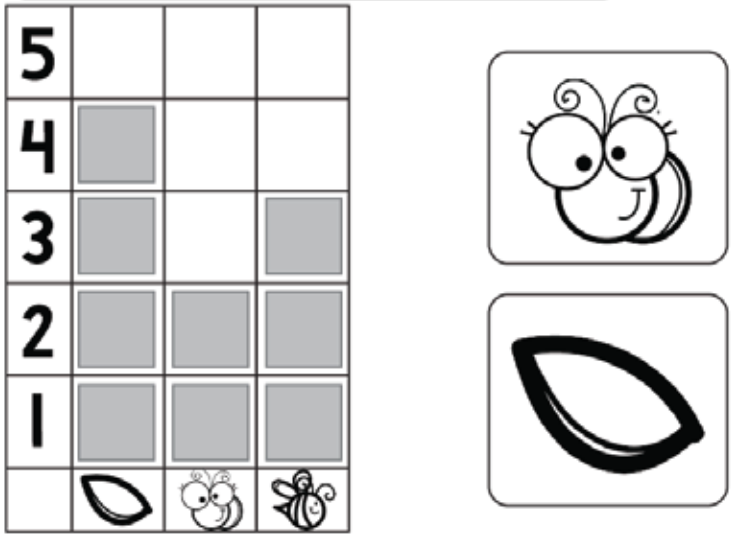

Which has more?

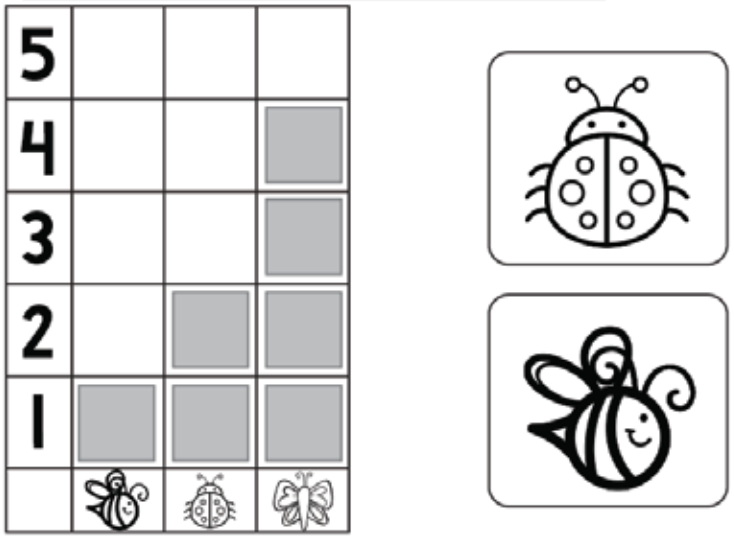

How many ?

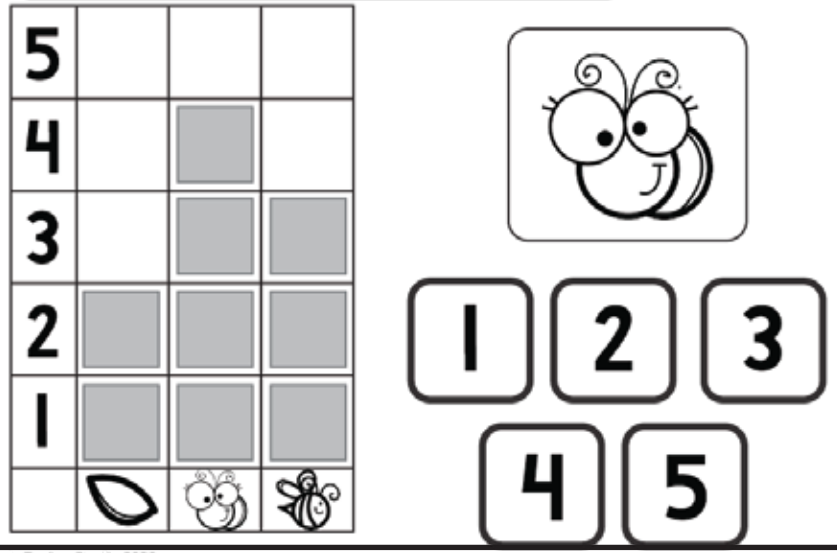

© Rhoda Design Studio 2024

NAME:

GRAPHING BUGS

DIRECTIONS: Look at the picture. Say the word. Color the beginning sound. Write the blend on the line to finish the word.

Color how many on the graph.

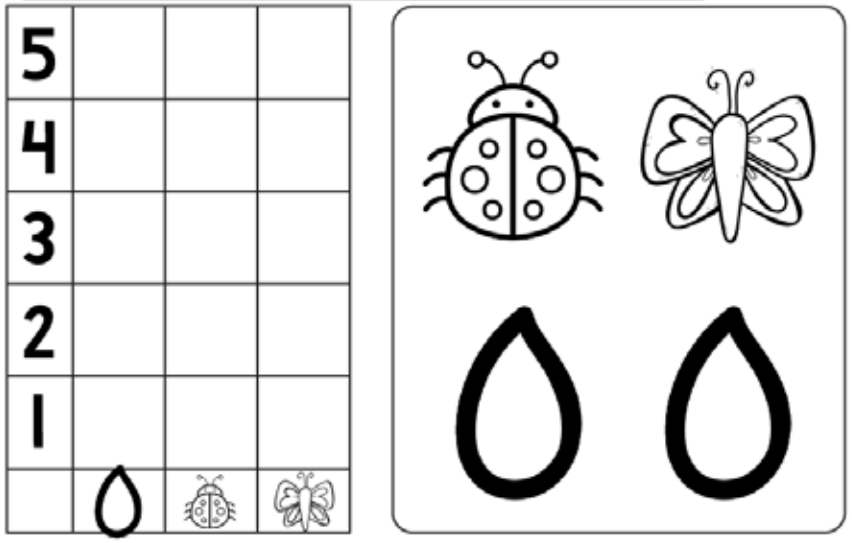

Which has less?

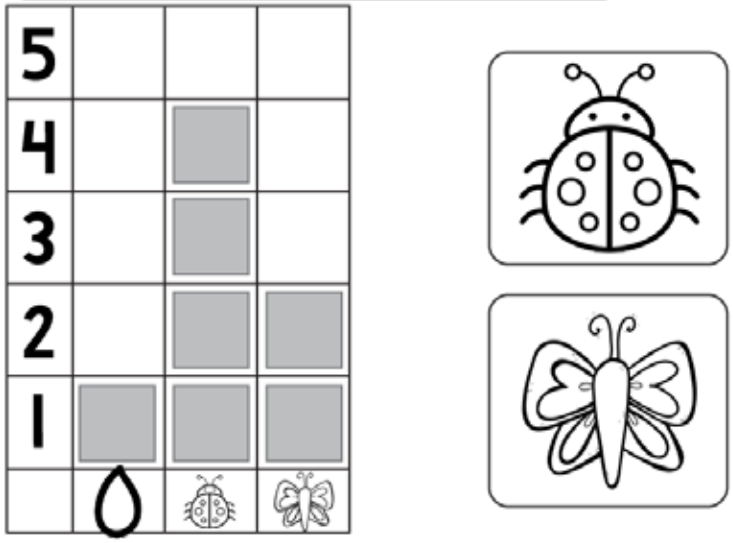

Which has more?

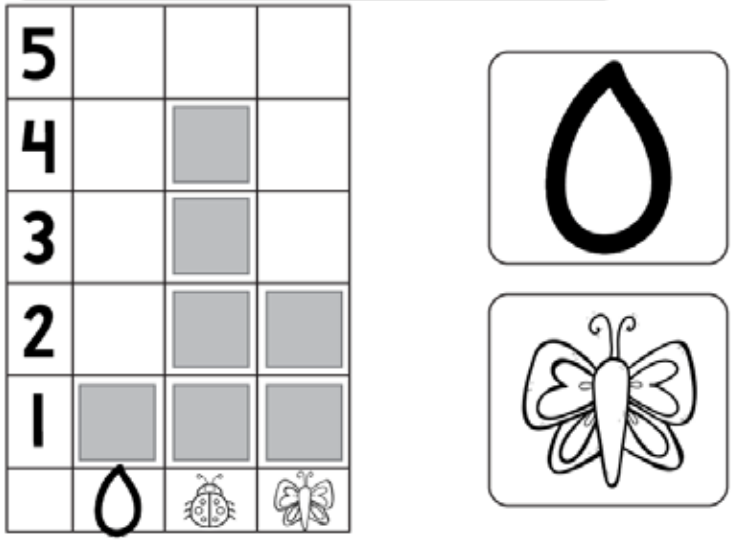

How many ?

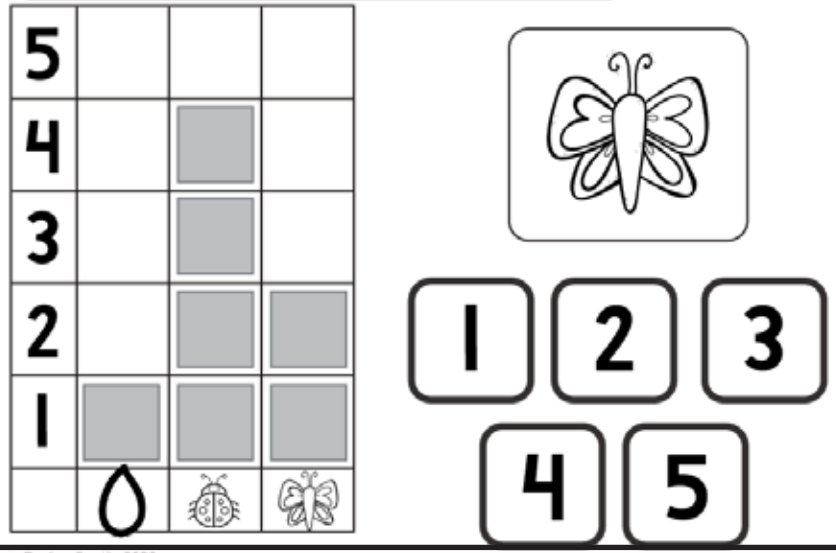

© Rhoda Design Studio 2024

NAME:

GRAPHING BUGS

DIRECTIONS: Look at the picture. Say the word. Color the beginning sound. Write the blend on the line to finish the word.

Color how many on the graph.

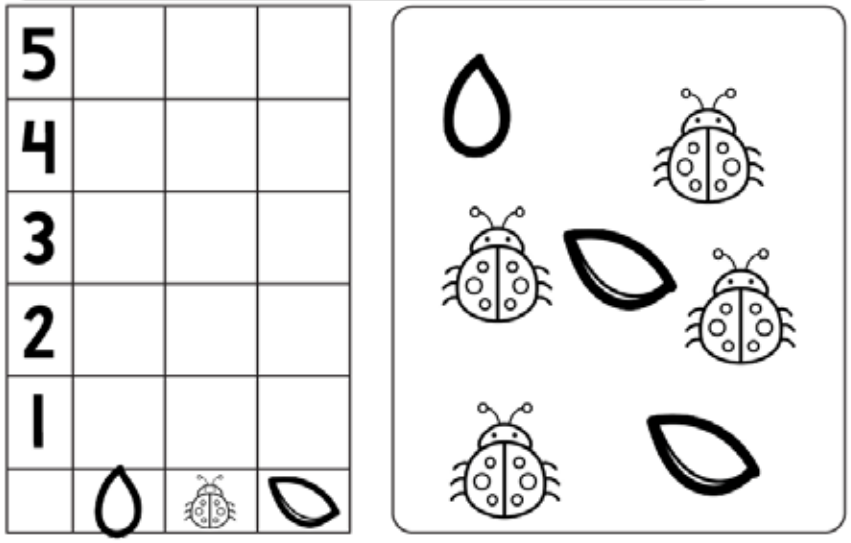

Which has less?

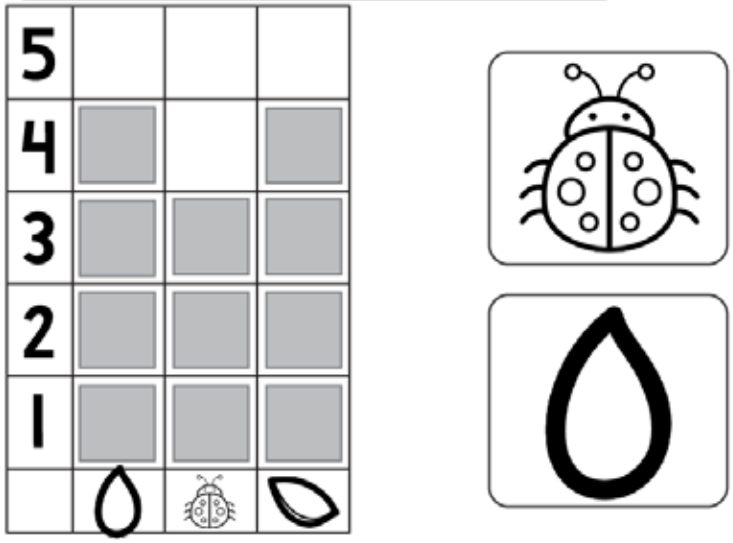

Which has more?

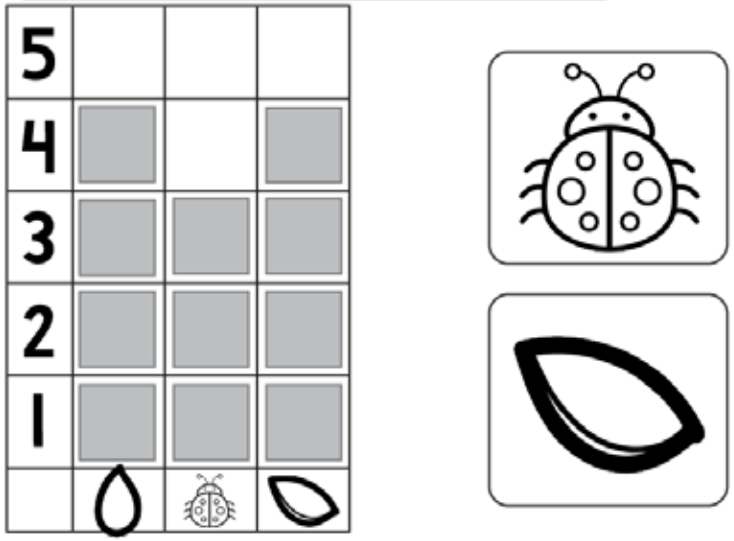

How many ?

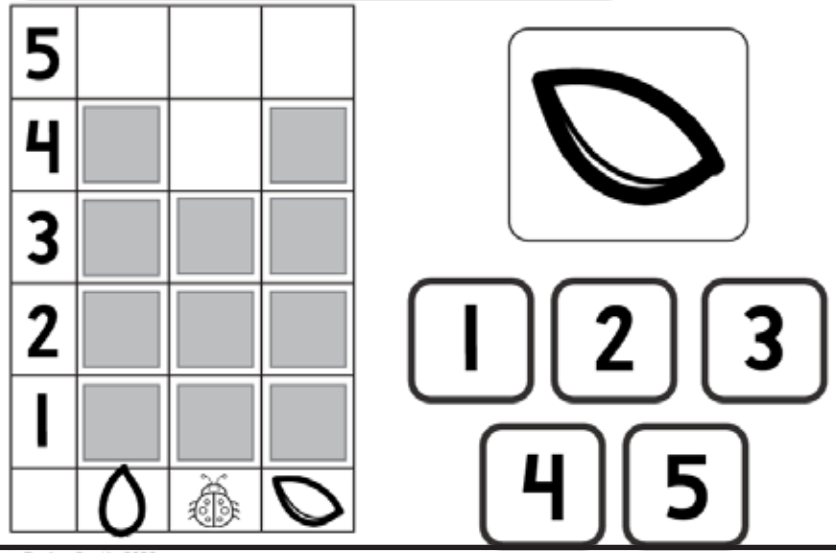

© Rhoda Design Studio 2024

NAME:

GRAPHING BUGS

DIRECTIONS: Look at the picture. Say the word. Color the beginning sound. Write the blend on the line to finish the word.

Color how many on the graph.

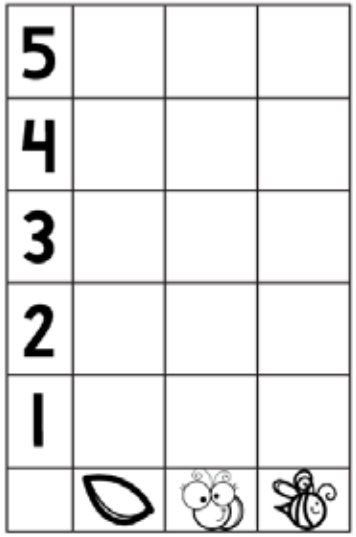

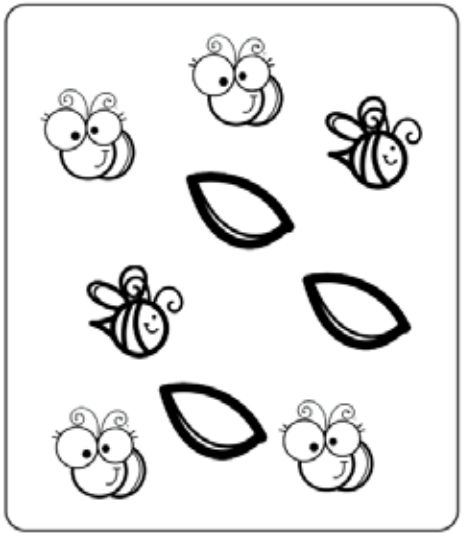

Which has less?

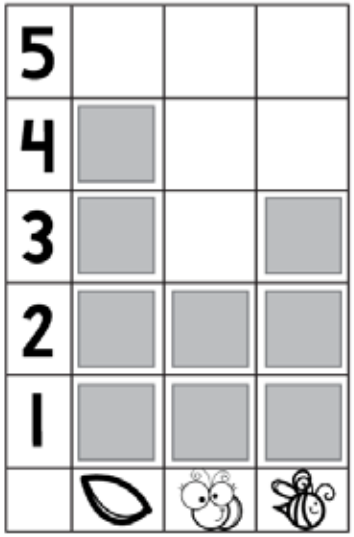

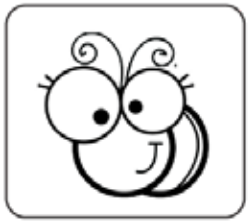

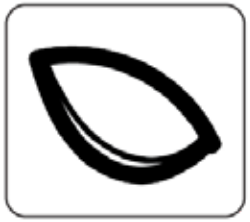

Which has more?

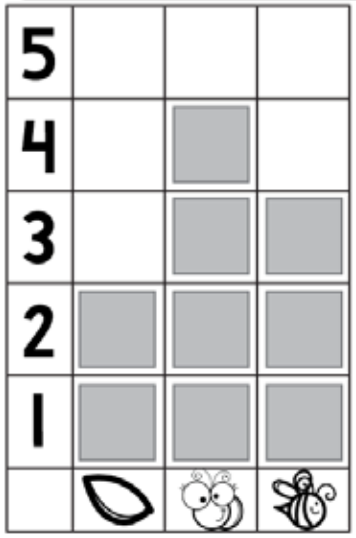

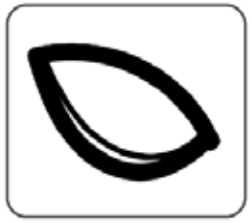

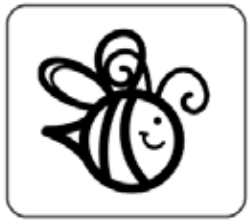

How many ?

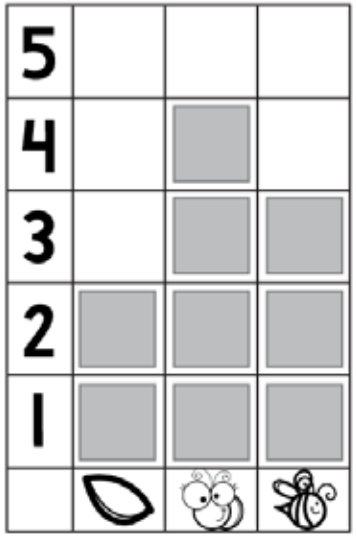

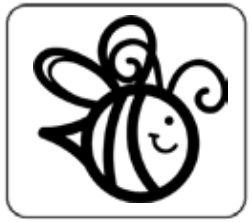

1 2 3

4 5

© Rhoda Design Studio 2024

NAME:

GRAPHING BUGS

DIRECTIONS: Look at the picture. Say the word. Color the beginning sound. Write the blend on the line to finish the word.

Color how many on the graph.

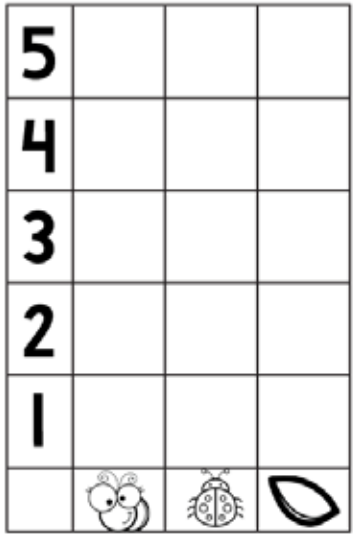

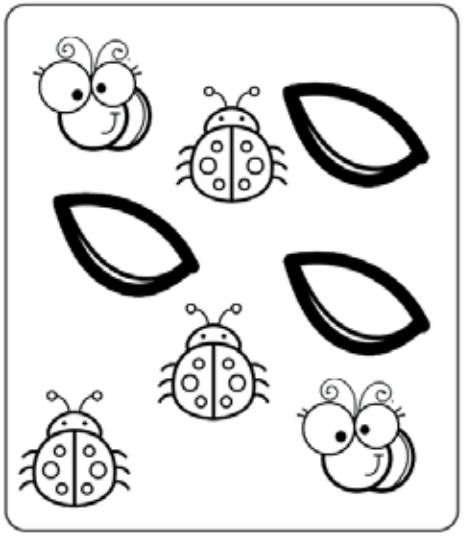

Which has less?

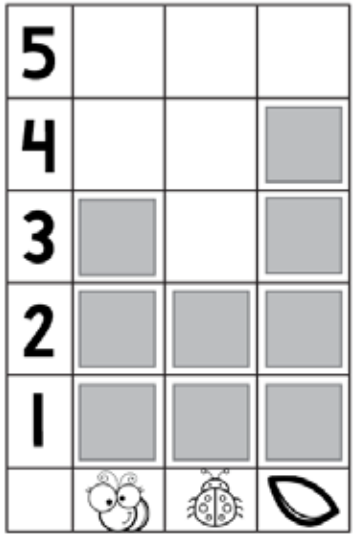

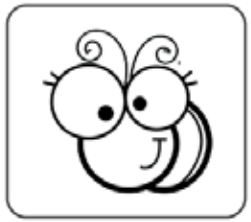

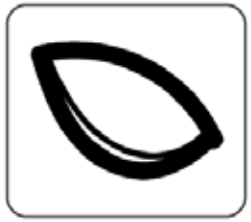

Which has more?

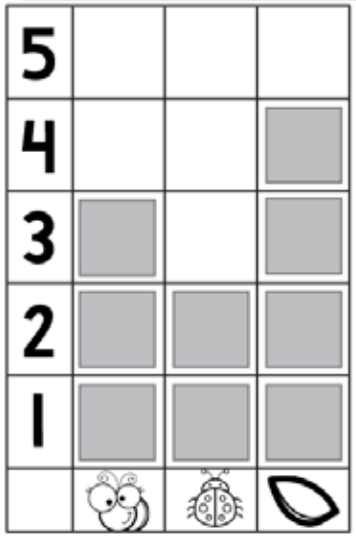

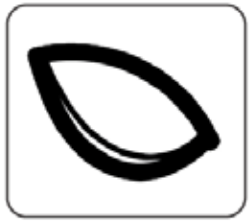

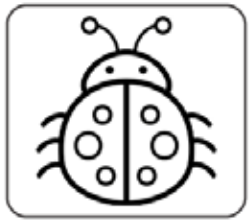

How many ?

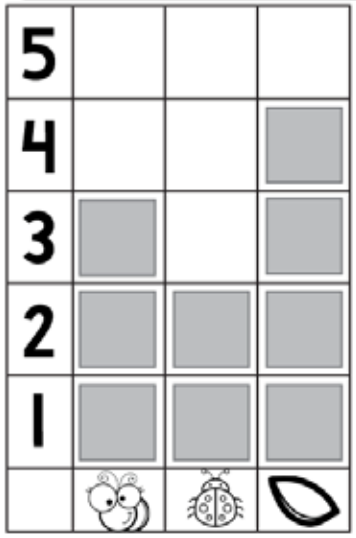

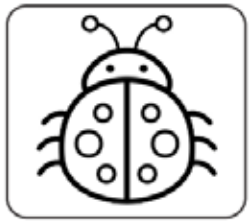

1 2 3

4 5

© Rhoda Design Studio 2024

NAME:

GRAPHING BUGS

DIRECTIONS: Look at the picture. Say the word. Color the beginning sound. Write the blend on the line to finish the word.

Color how many on the graph.

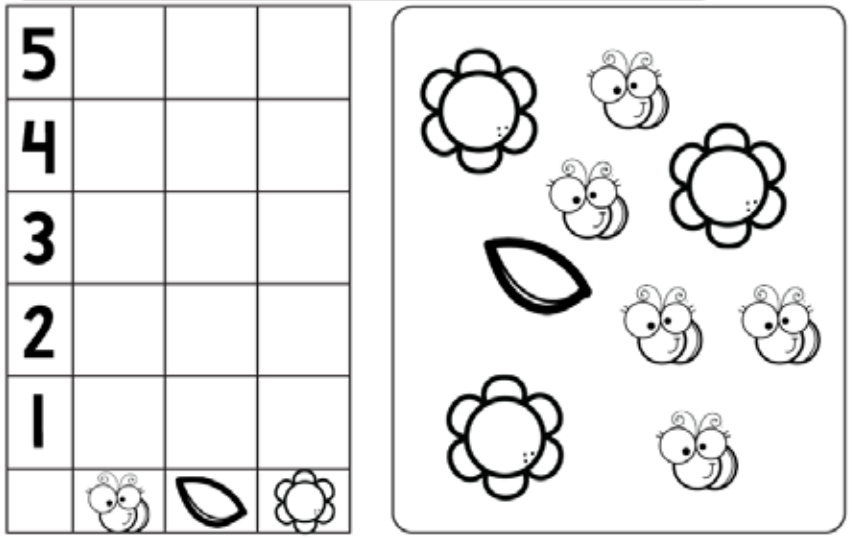

Which has less?

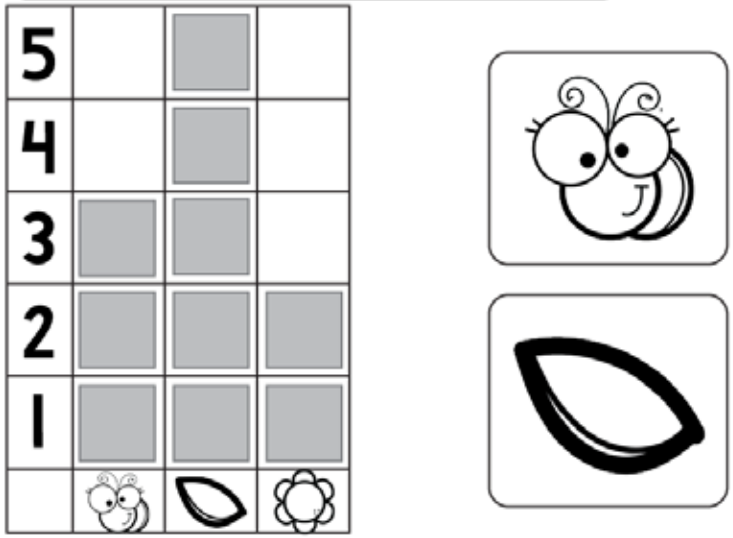

Which has more?

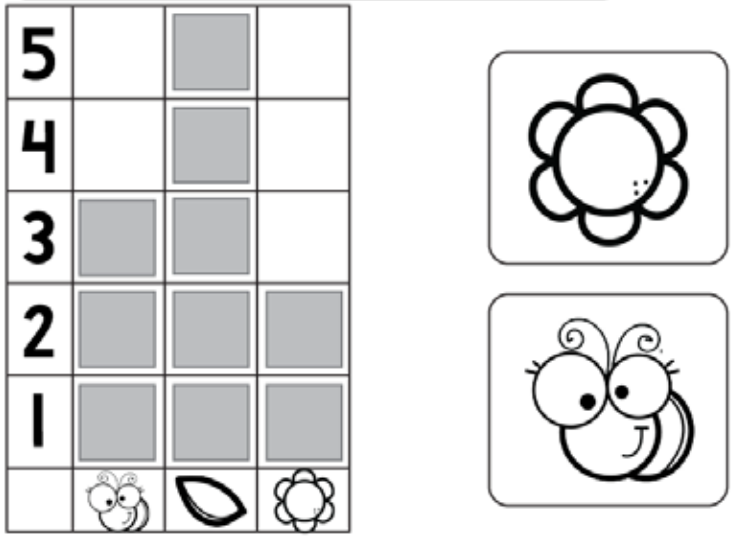

How many ?

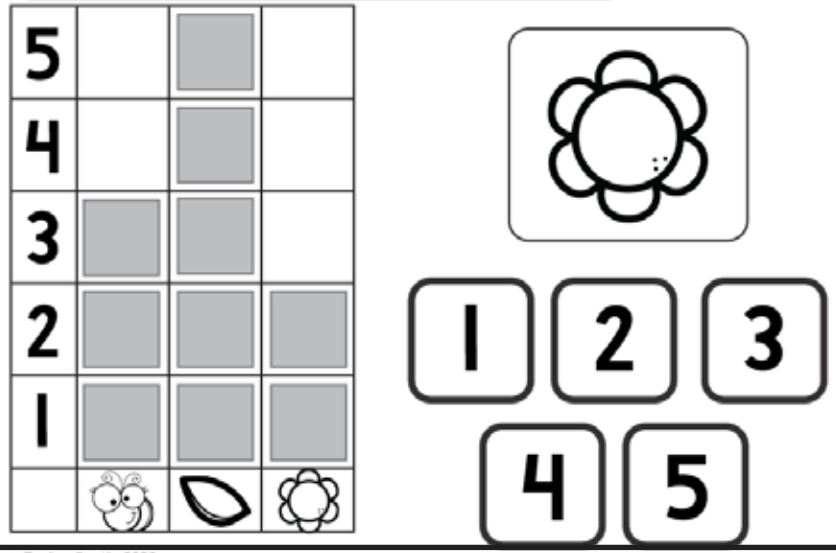

© Rhoda Design Studio 2024

NAME:

GRAPHING BUGS

DIRECTIONS: Look at the picture. Say the word. Color the beginning sound. Write the blend on the line to finish the word.

Color how many on the graph.

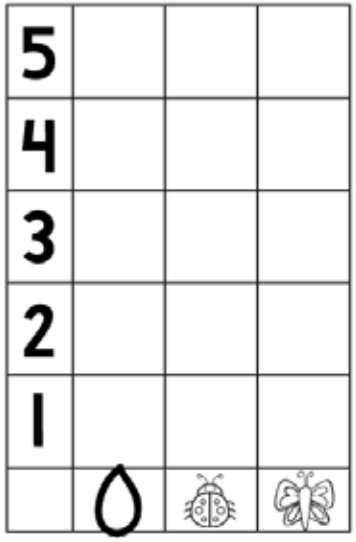

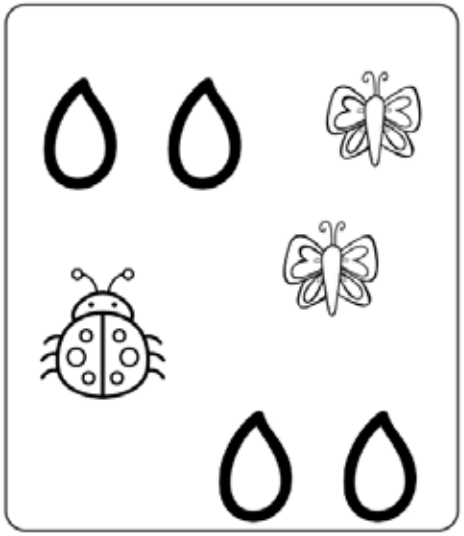

Which has less?

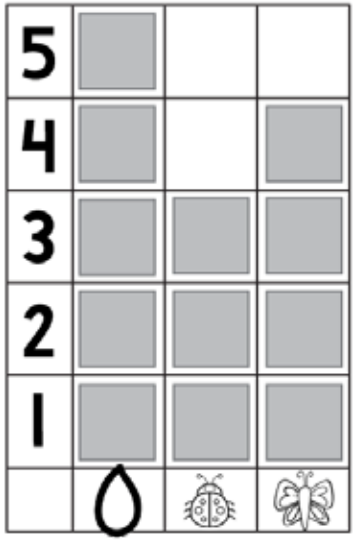

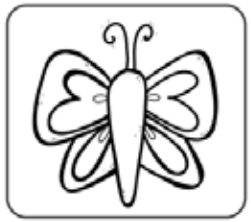

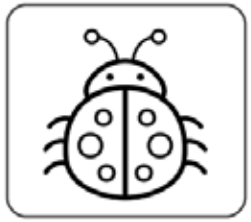

Which has more?

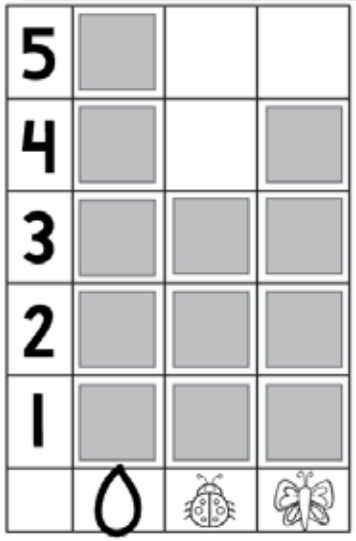

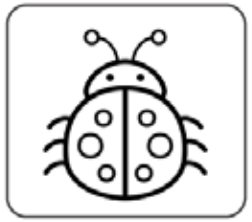

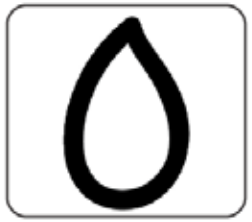

How many ?

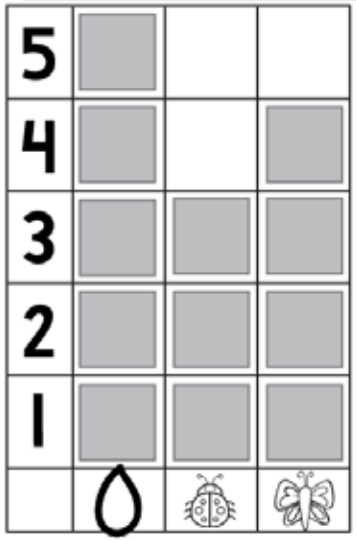

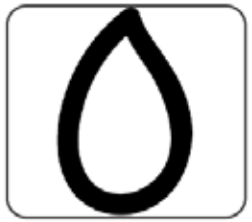

1 2 3

4 5

© Rhoda Design Studio 2024

Kinder-1st Resources {Click to Buy}

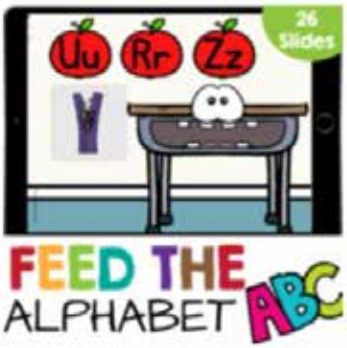

Feed the School Friend: Letter Practice Kindergarten ...

$3.00

★★★★★ 1

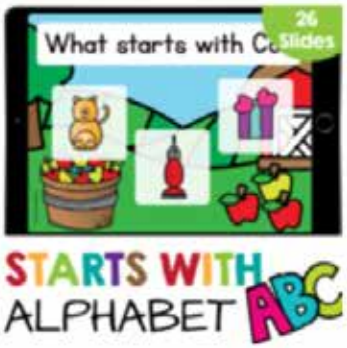

Starts With Letter Recognition Alphabet Practice Kindergarten ...

$3.00

★★★★★ 3

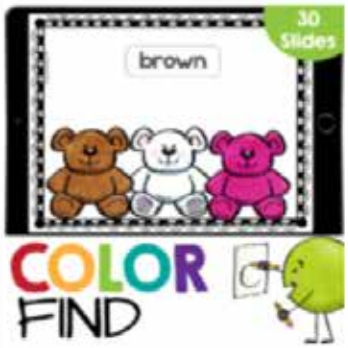

Find the Color: Color Words Kindergarten Reading Google ...

$3.00

★★★★★ 1

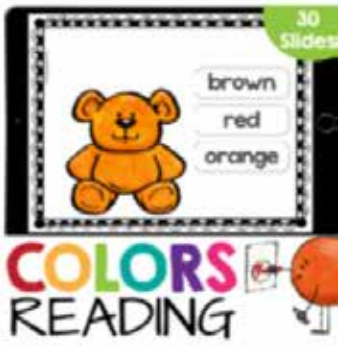

Reading Color Words Kindergarten Reading Google Sl ...

$3.00

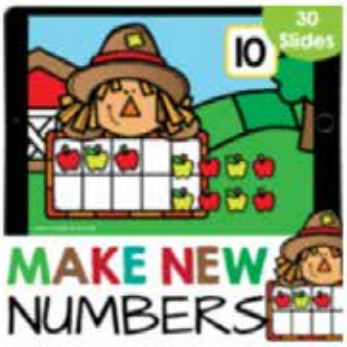

Apples Numbers with Ten Frames: Counting to 10 Kindergarten ...

$3.00

★★★★½ 3

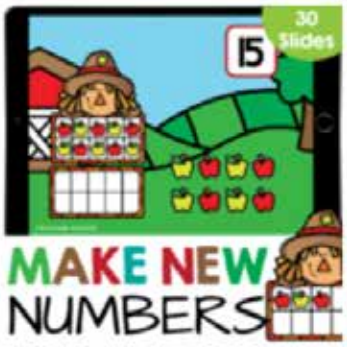

Apples Teen Numbers with Ten Frames: Counting to 20 ...

$3.00

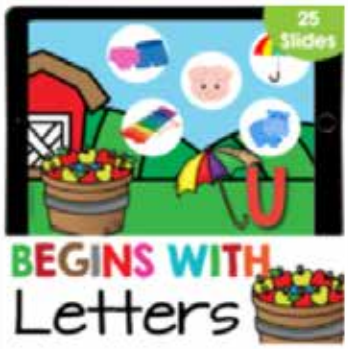

Apples: Begins With Alphabet Kindergarten Reading Google ...

$3.00

★★★★☆ 1

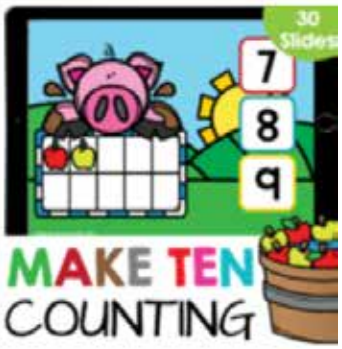

How Many to Make 10 with Apples Kindergarten Math Google ...

$3.00

★★★★½ 2

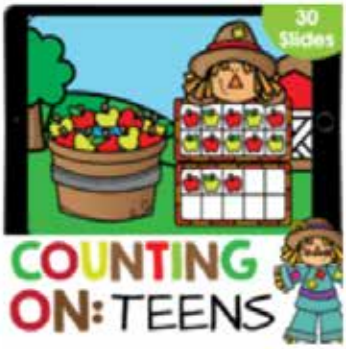

Apple Counting On Teens with Ten Frames: 11-20 Kindergarten ...

$3.00

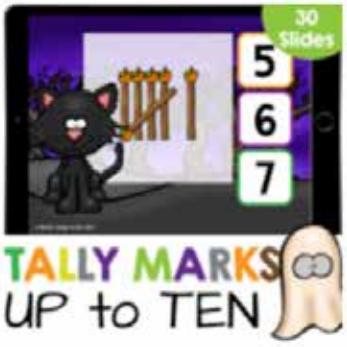

Halloween Tally Marks: Counting 1-10 Kindergarten Math ...

$3.00

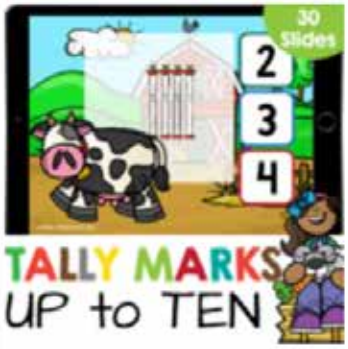

Farm Tally Marks: Counting 1-10 Kindergarten Math

$3.00

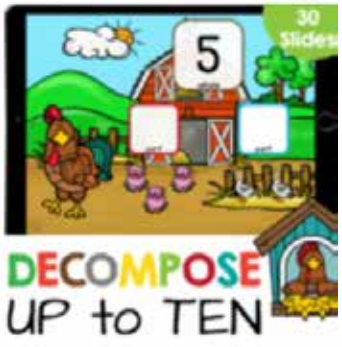

Farm Theme Number Bonds 3-10: Decomposing Numbers Math ...

$3.00

★★★★★ 1

© Rhoda Design Studio 2024