NAME:

How Many? Base 10 pg. 1

DIRECTIONS: Count the Base 10 Blocks. Color in the number box with the correct number.

5 6 7

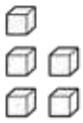

17 18 19

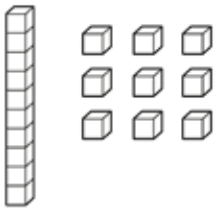

6 7 8

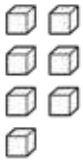

8 9 10

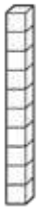

14 15 16

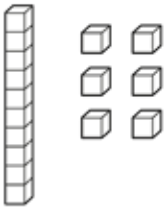

18 19 20

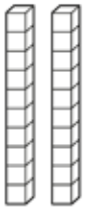

8 9 10

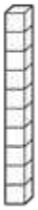

6 7 8

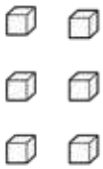

© Rhoda Design Studio 2024

NAME:

How Many? Base 10 pg. 2

DIRECTIONS: Count the Base 10 Blocks. Color in the number box with the correct number.

17 18 19

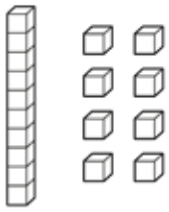

11 12 13

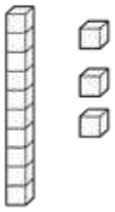

14 15 16

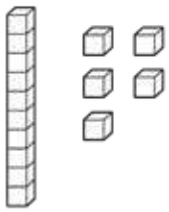

18 19 20

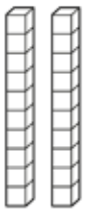

8 9 10

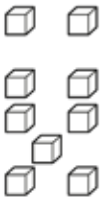

11 12 13

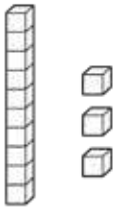

11 12 13

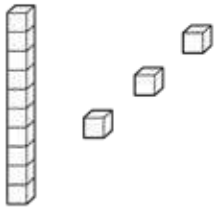

14 15 16

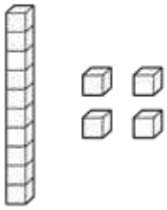

© Rhoda Design Studio 2024

NAME:

How Many? Base 10 pg. 3

DIRECTIONS: Count the Base 10 Blocks. Color in the number box with the correct number.

14 15 16

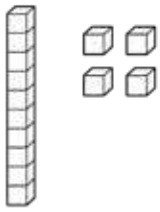

1 2 3

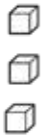

14 15 16

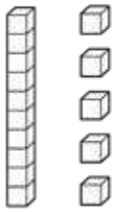

14 15 16

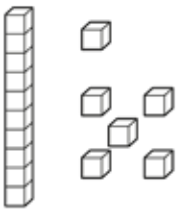

17 18 19

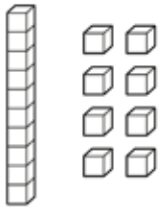

18 19 20

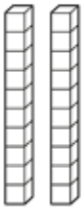

18 19 20

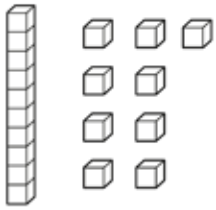

17 18 19

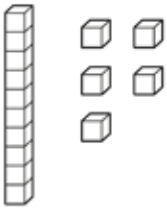

© Rhoda Design Studio 2024

NAME:

How Many? Base 10 pg. 4

DIRECTIONS: Count the Base 10 Blocks. Color in the number box with the correct number.

11 12 13

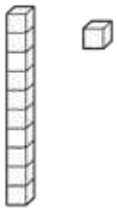

20 19 18

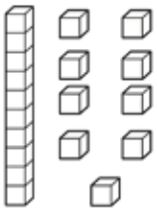

14 15 16

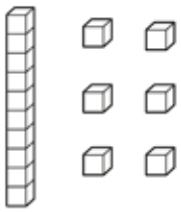

11 12 13

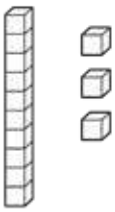

18 19 20

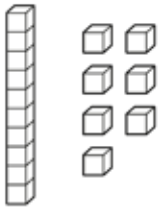

11 12 13

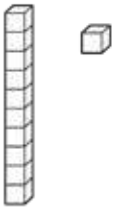

12 13 14

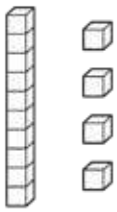

11 12 13

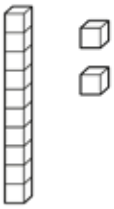

© Rhoda Design Studio 2024

Kinder-1st Resources {Click to Buy}

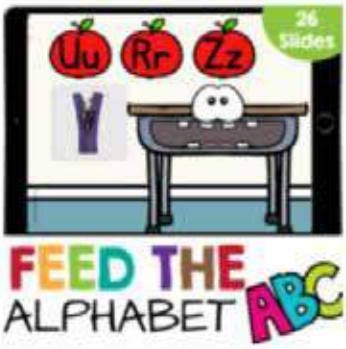

Feed the School Friend: Letter Practice Kindergarten ...

$3.00

★★★★★ 1

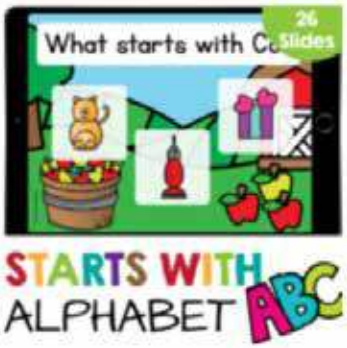

Starts With Letter Recognition Alphabet Practice Kindergarten ...

$3.00

★★★★★ 3

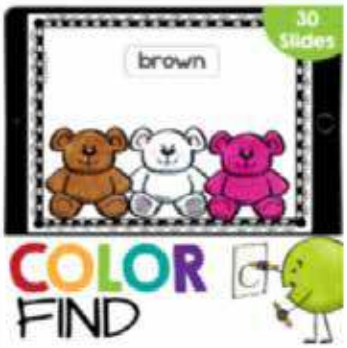

Find the Color: Color Words Kindergarten Reading Google ...

$3.00

★★★★★ 1

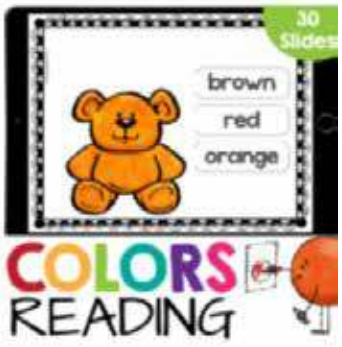

Reading Color Words Kindergarten Reading Google Sl ...

$3.00

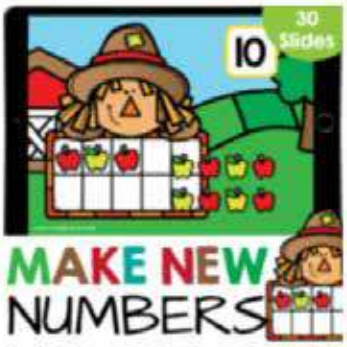

Apples Numbers with Ten Frames: Counting to 10 Kindergarten ...

$3.00

★★★★½ 3

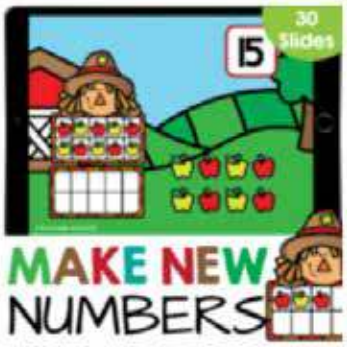

Apples Teen Numbers with Ten Frames: Counting to 20 ...

$3.00

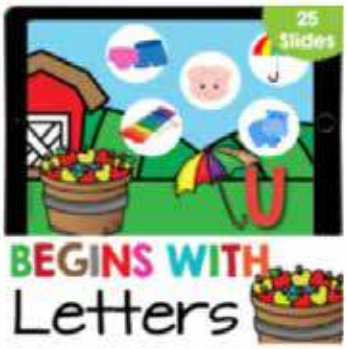

Apples: Begins With Alphabet Kindergarten Reading Google ...

$3.00

★★★★ 1

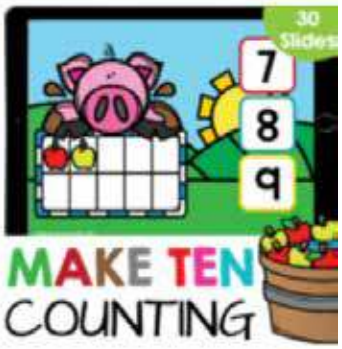

How Many to Make 10 with Apples Kindergarten Math Google ...

$3.00

★★★★½ 2

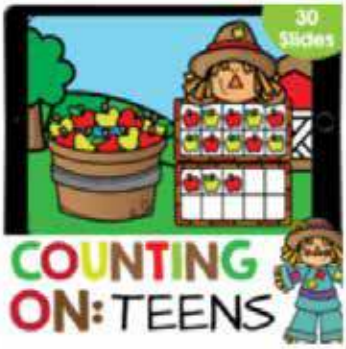

Apple Counting On Teens with Ten Frames: 11-20 Kindergarten ...

$3.00

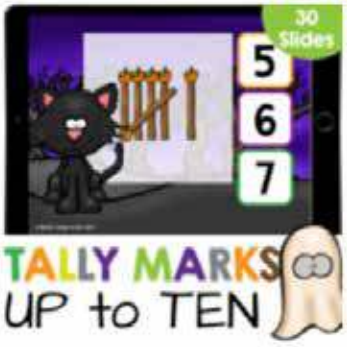

Halloween Tally Marks: Counting 1-10 Kindergarten Math ...

$3.00

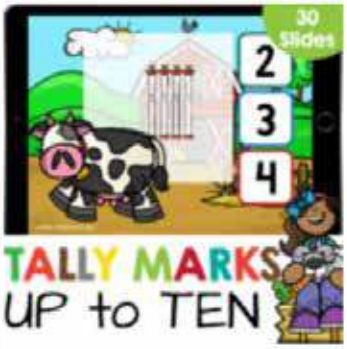

Farm Tally Marks: Counting 1-10 Kindergarten Math

$3.00

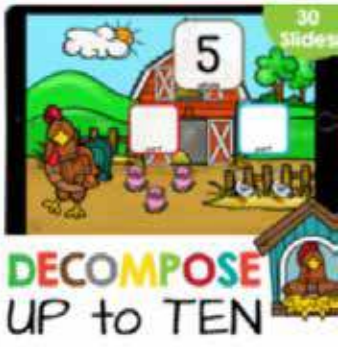

Farm Theme Number Bonds 3-10: Decomposing Numbers Math ...

$3.00

★★★★★ 1

© Rhoda Design Studio 2024